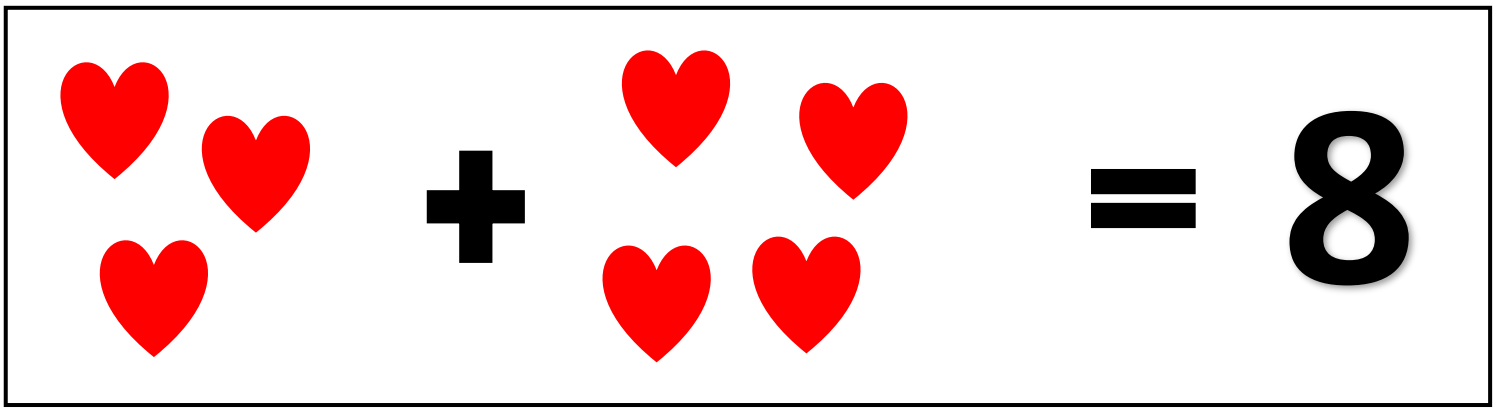

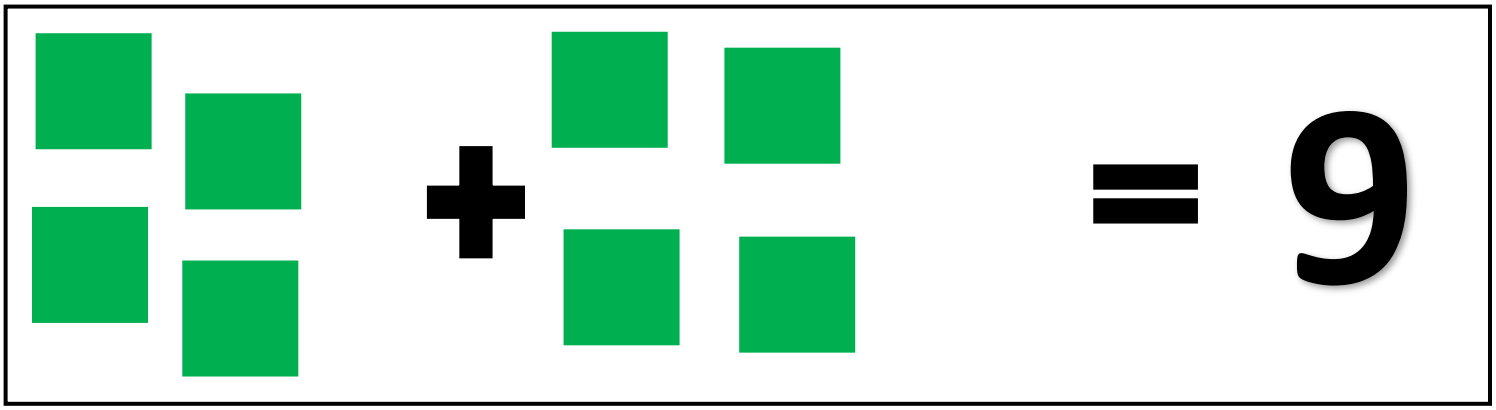

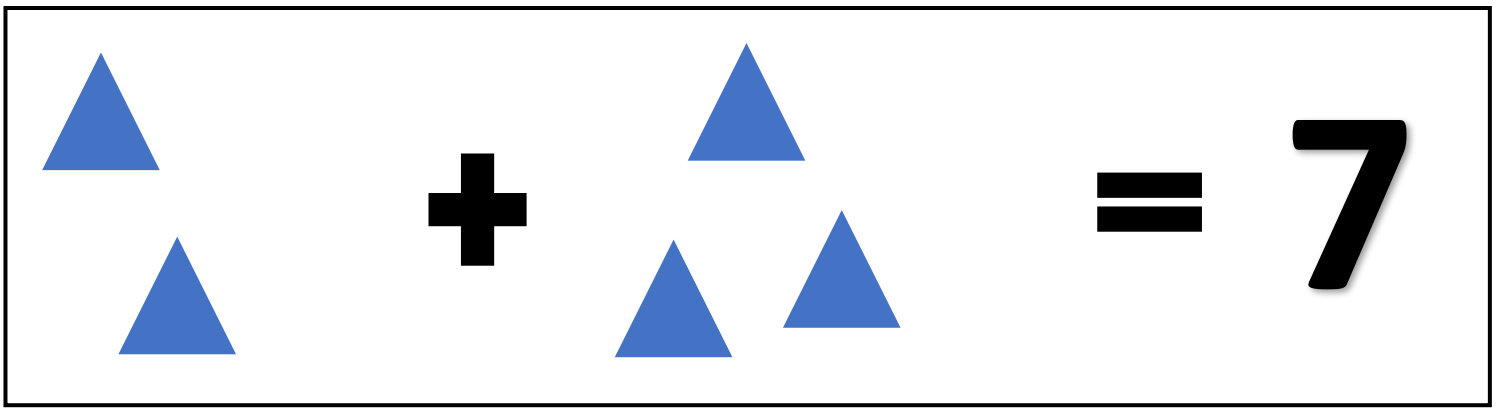

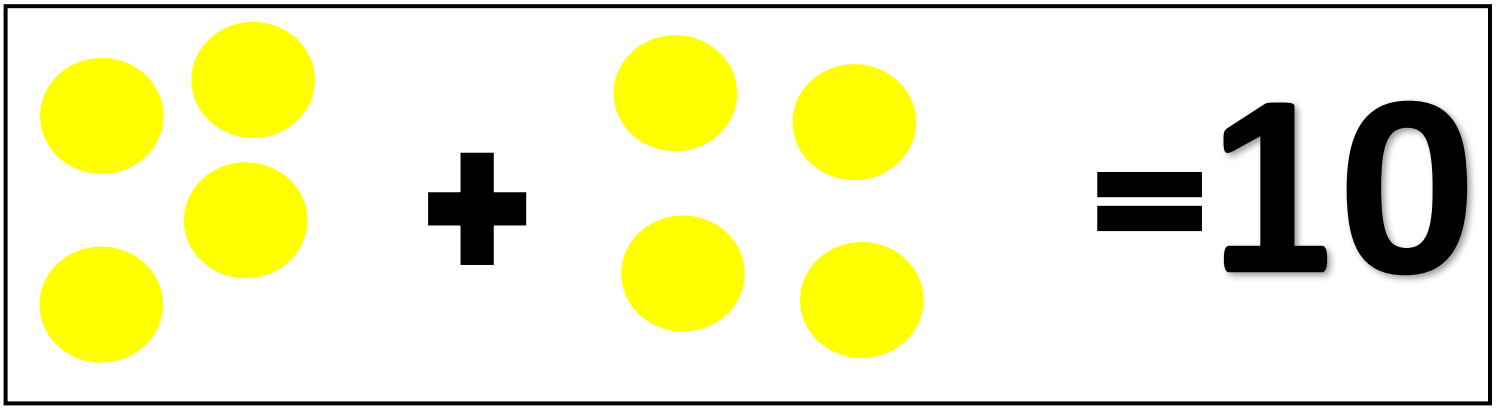

Hér fyrir neðan er búið að gera nokkur plúsdæmi. Það vantar hins vegar í dæmin svo útkoman verði rétt. Teiknaðu í rammana það sem upp á vantar svo dæmin verði rétt Hvað vantar t.d. mörg hjörtu í fyrsta dæmið svo útkoman verði 8?